Name_____ Date_____

Geometry – Area of Composite Shapes

Find the area (or shaded area) of each shape.

1)

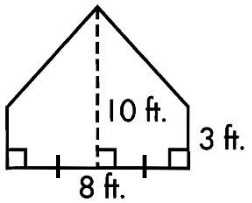

2)

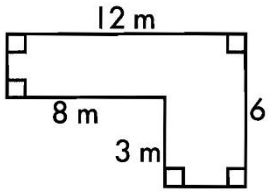

3)

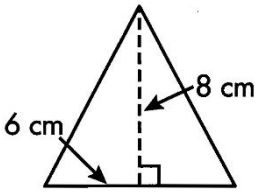

4)

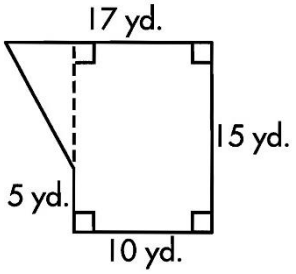

5)

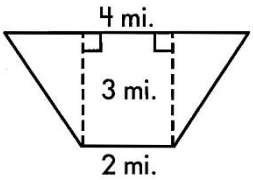

6)

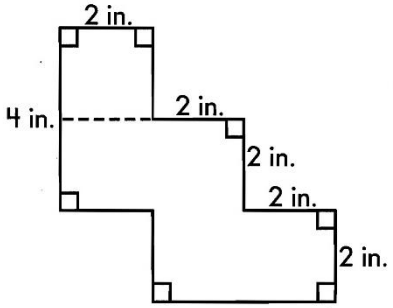

7)

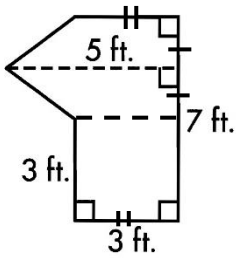

8)

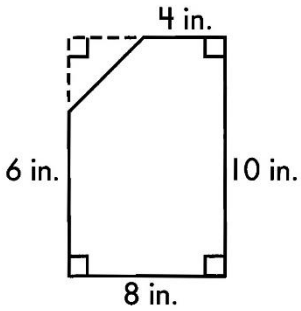

9)

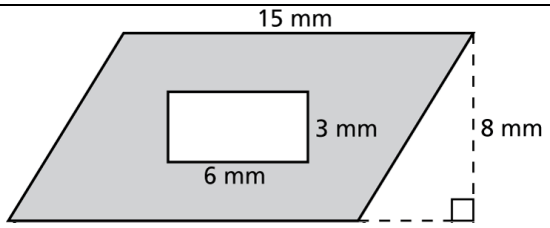